Horse and Pony
KS2 Tuesday
Maths

Area and Perimeter

Here are some horse paddocks. Find the area and perimeter of these paddocks.

1.

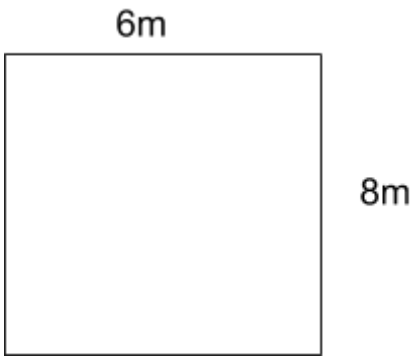

2.

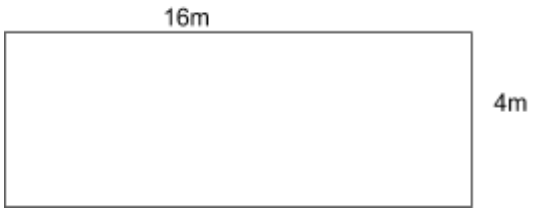

3.

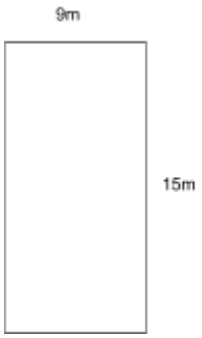

4.

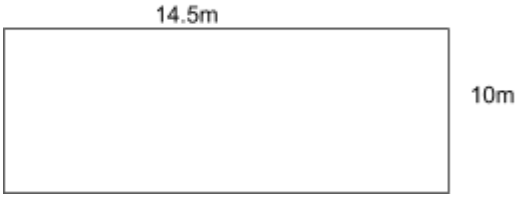

5.

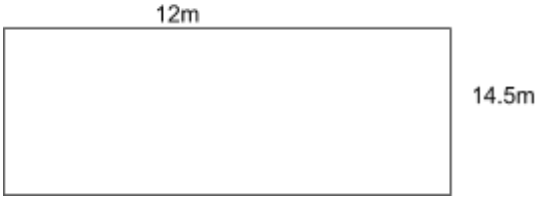

6.

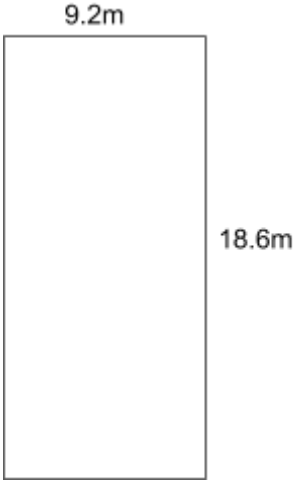

7.

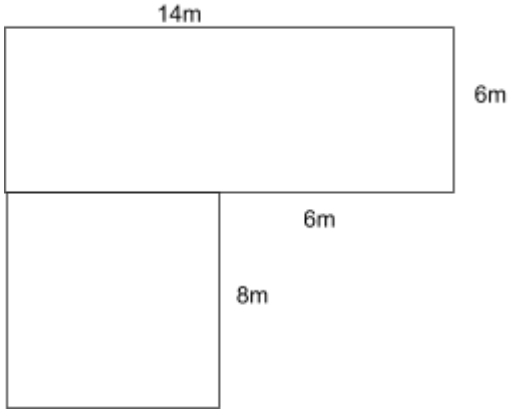

8.

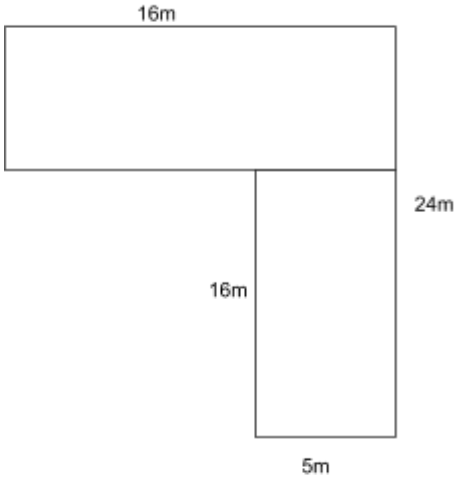