Environmental Friends
KS1
Wednesday - Maths

Weight

Heavy or light

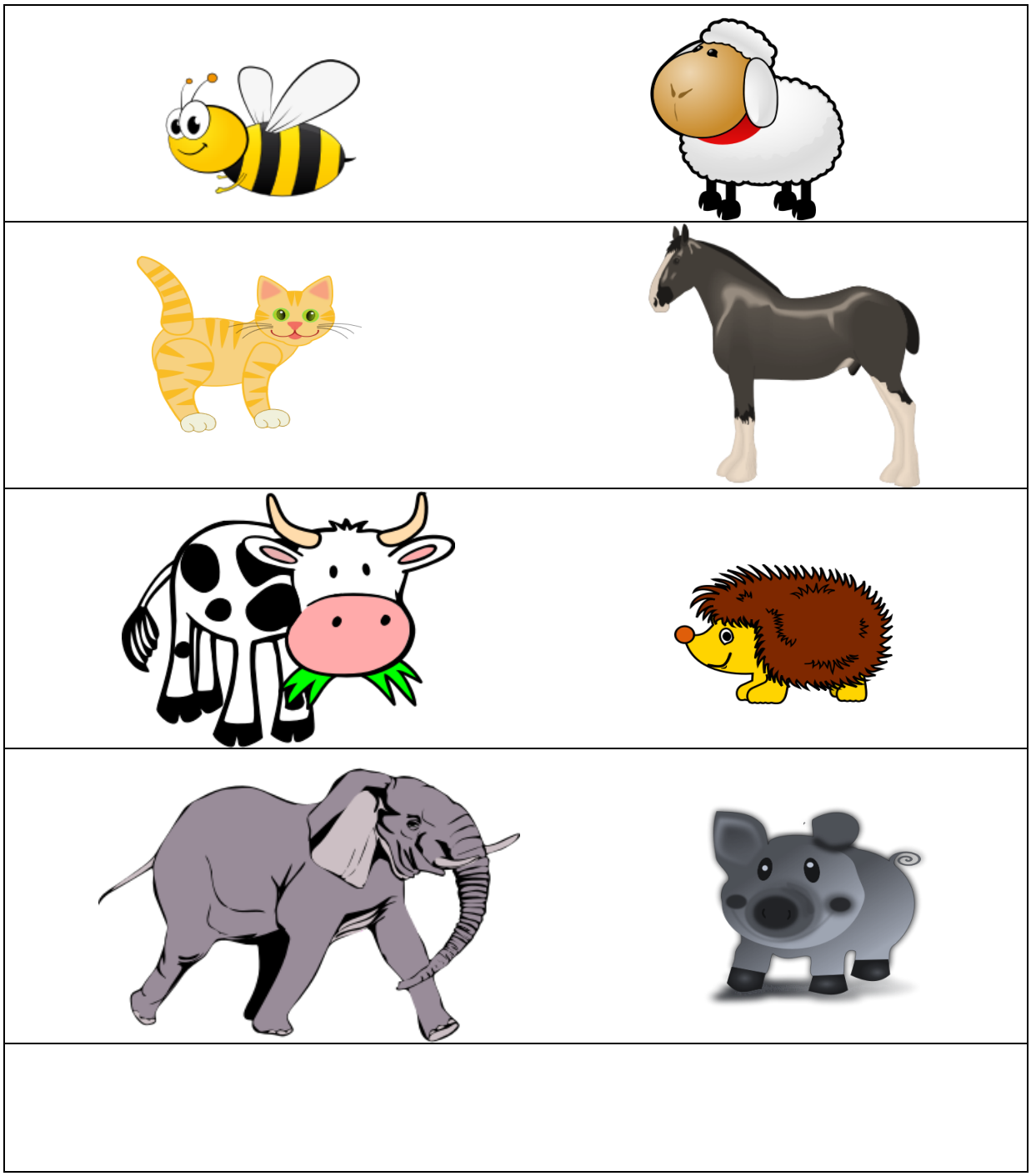

Look at these pairs of animals. Circle the animal that is lightest.

Circle the lightest animal in each pair

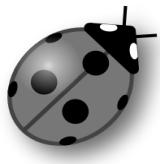
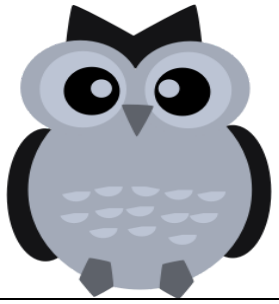

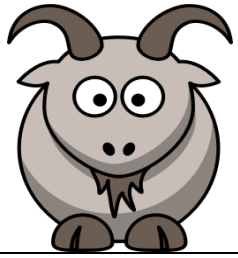
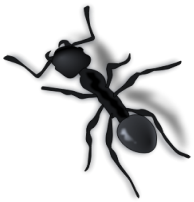

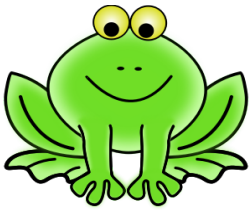
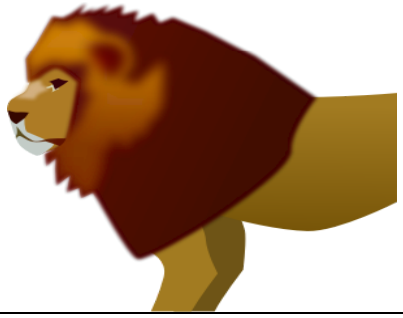

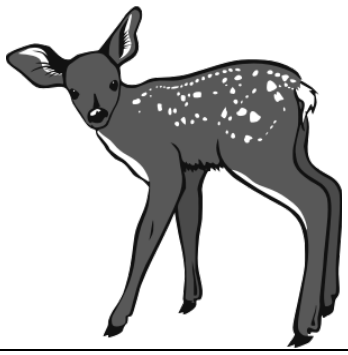
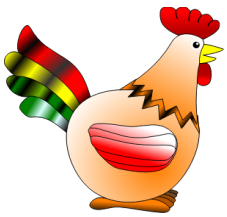

Extension

Find some animal toys.
Weigh them, and record how much they weigh.
Organise these from lightest to heaviest.